1. Classifying Objects

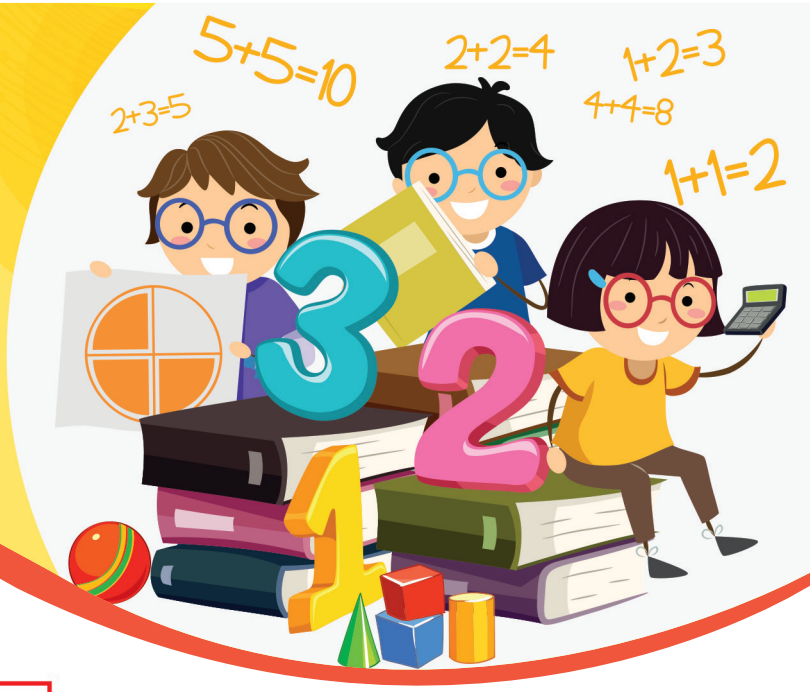

Q1. Circle the bigger bird in each pair.

a. 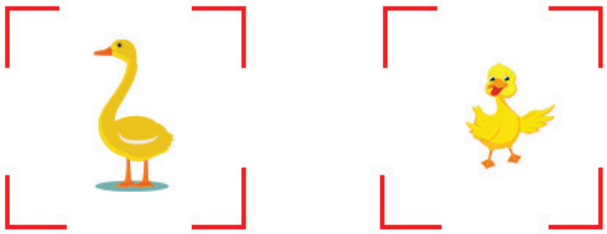

b. 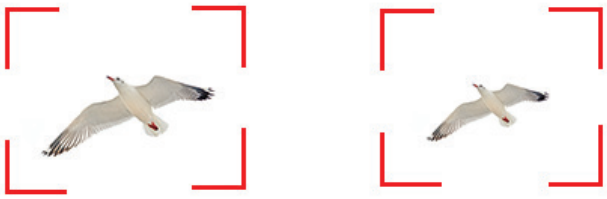

Q2. Do as directed:

a.

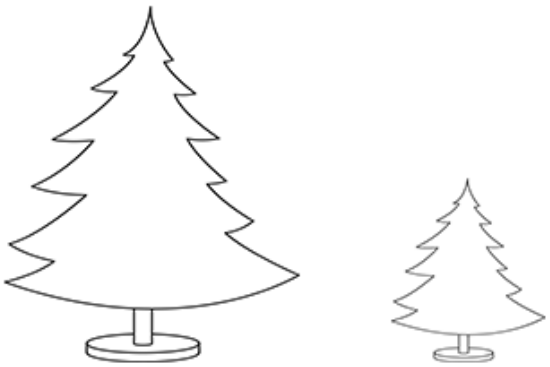

Colour the taller tree.

Copyright © 2017 Macmillan Publishers India Private Limited. All rights reserved.

b.

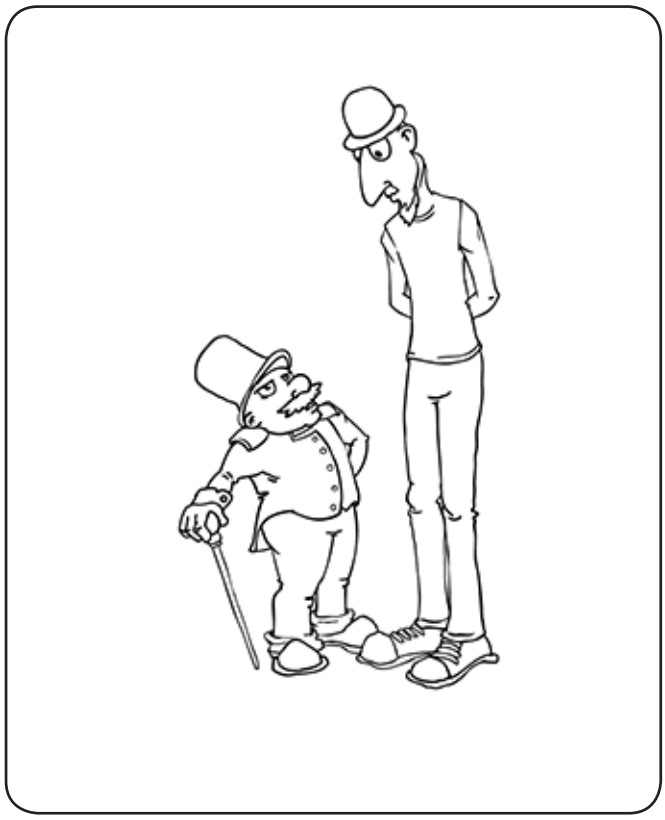

Colour the short man.

Q3.

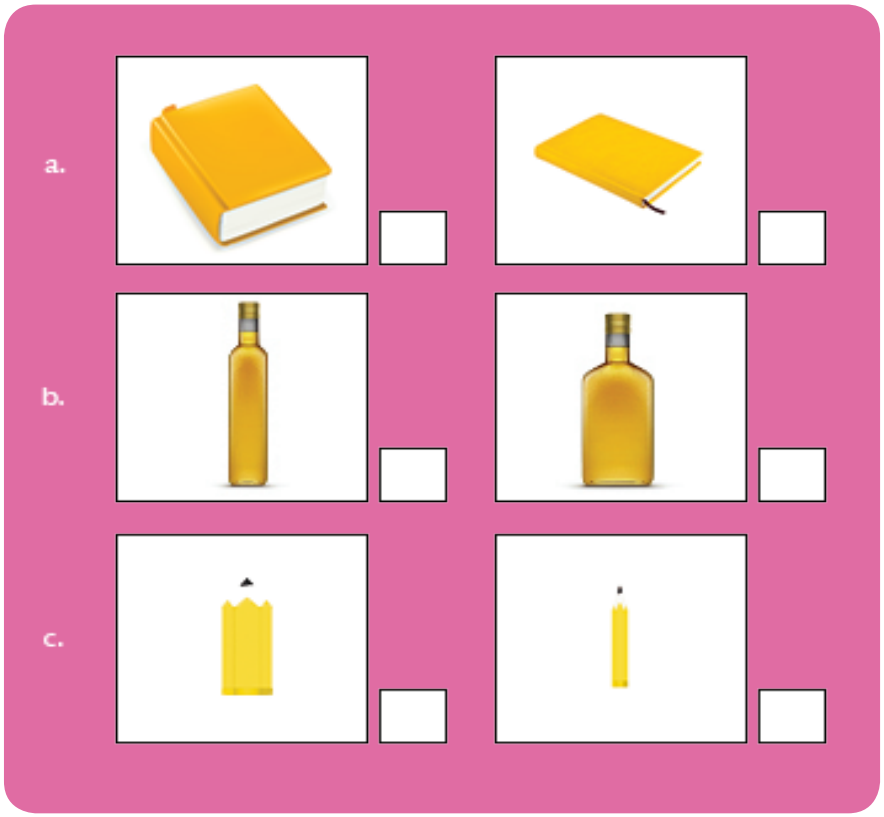

Tick (✓) the thicker object in each pair.

Copyright © 2017 Macmillan Publishers India Private Limited. All rights reserved.

Q4.

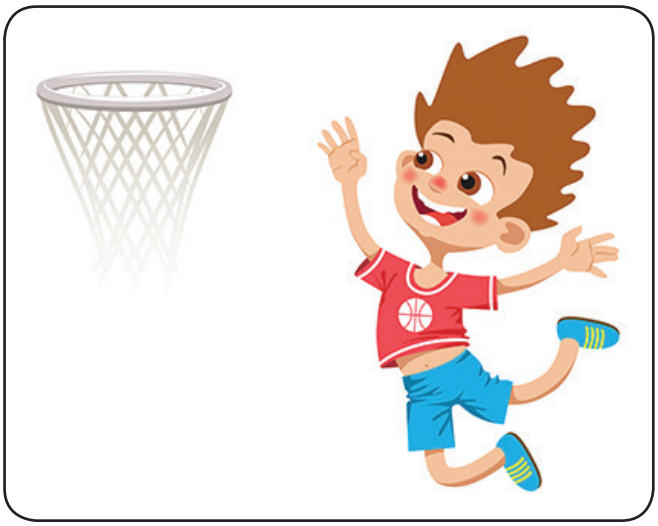

Draw a ball so that it is higher than the boy.

Q5. Circle an object in the box to make each statement true.

a. 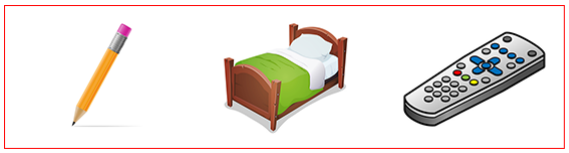 is heavier than a 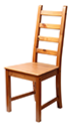

b. 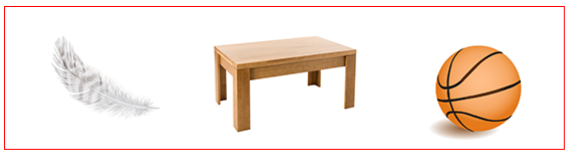 is lighter than a 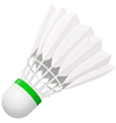

Q6.

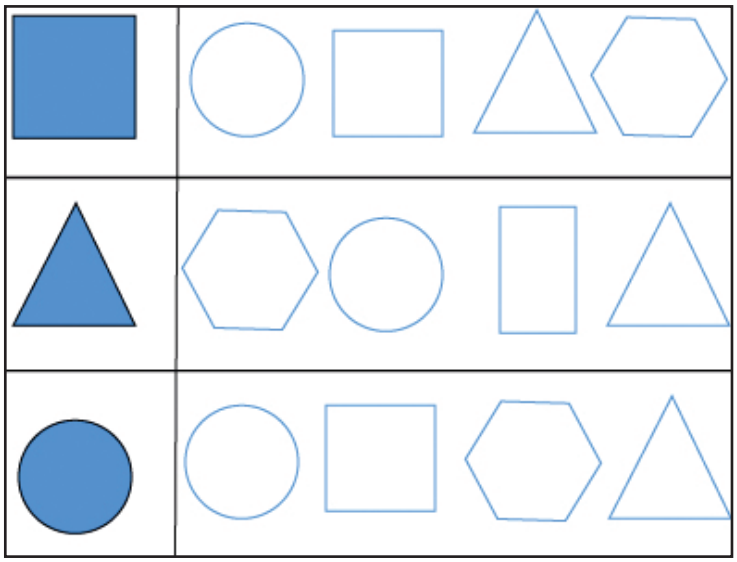

Colour the shape that is same as the first one.

Copyright © 2017 Macmillan Publishers India Private Limited. All rights reserved.

Q7.

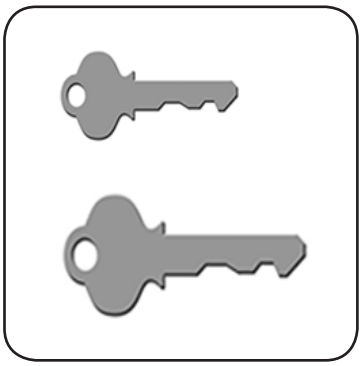

Circle the longer key.

Q8. Fill in the pot with flowers to make each sentence true.

a. 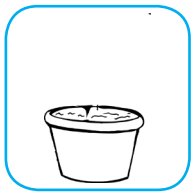 has less flowers than 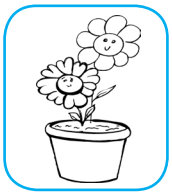 .

b. 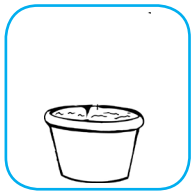 has more flowers than 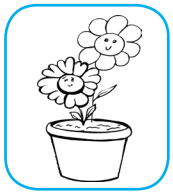 .

Q9.

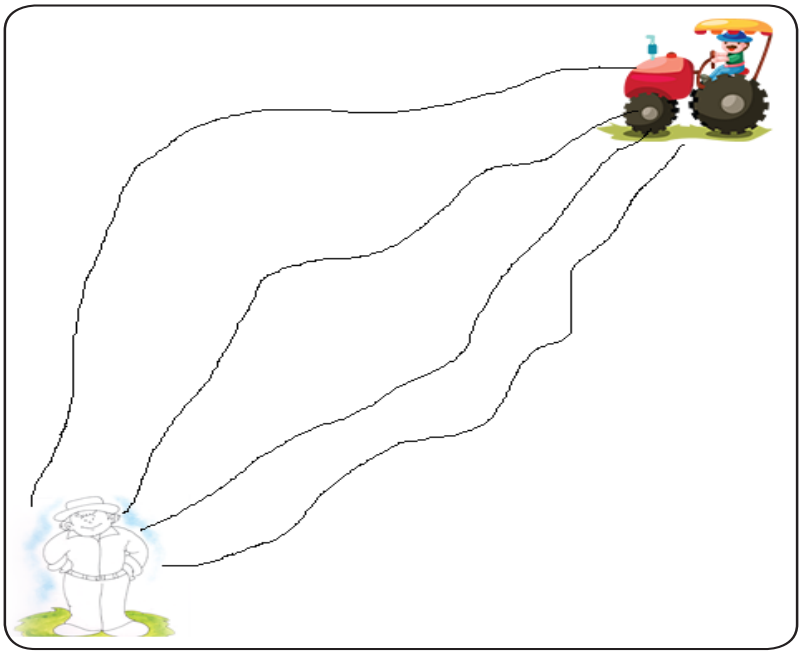

Two roads lead to Amit's farm. He wants to take the tractor to his farm, so he needs to take the wider road. Help Amit find the wider road by colouring it yellow.

Copyright © 2017 Macmillan Publishers India Private Limited. All rights reserved.

Q10. Tick (✓) the correct picture.

a. The dog is outside the kennel.

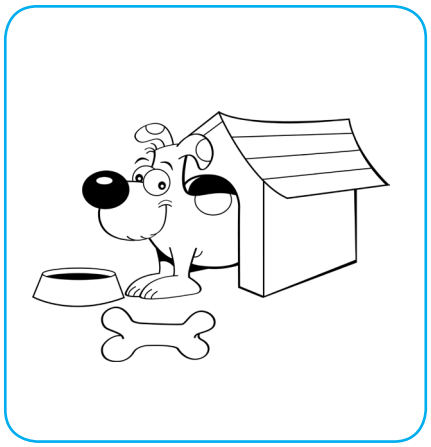

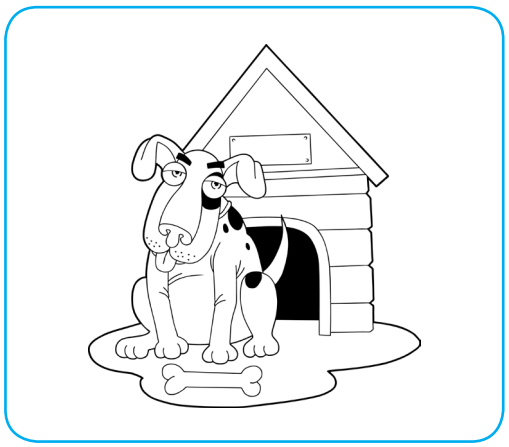

b. Flowers are inside the vase.

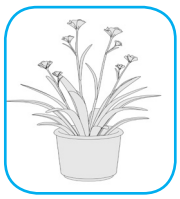

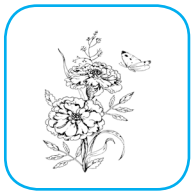

Q11.

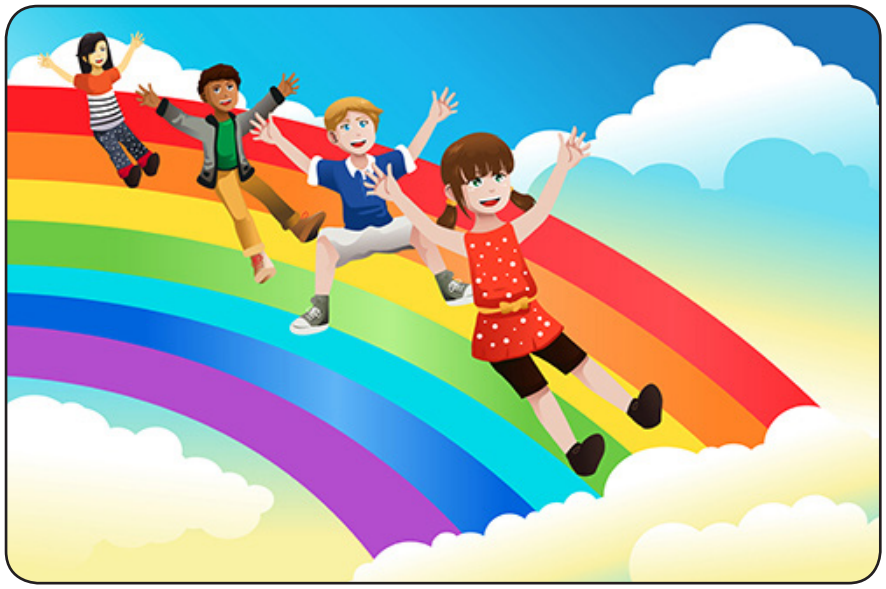

Write 'T' for the child who is at the top of the swing and 'B' for the one who is at the bottom.

Copyright © 2017 Macmillan Publishers India Private Limited. All rights reserved.

Q12. Tick (✓) the objects that are usually kept above the table.

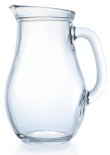

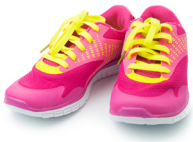

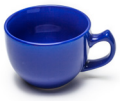

Q13.

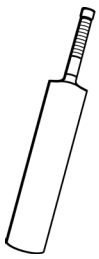

Draw 2 balls on the right side of the bat.

Q14.

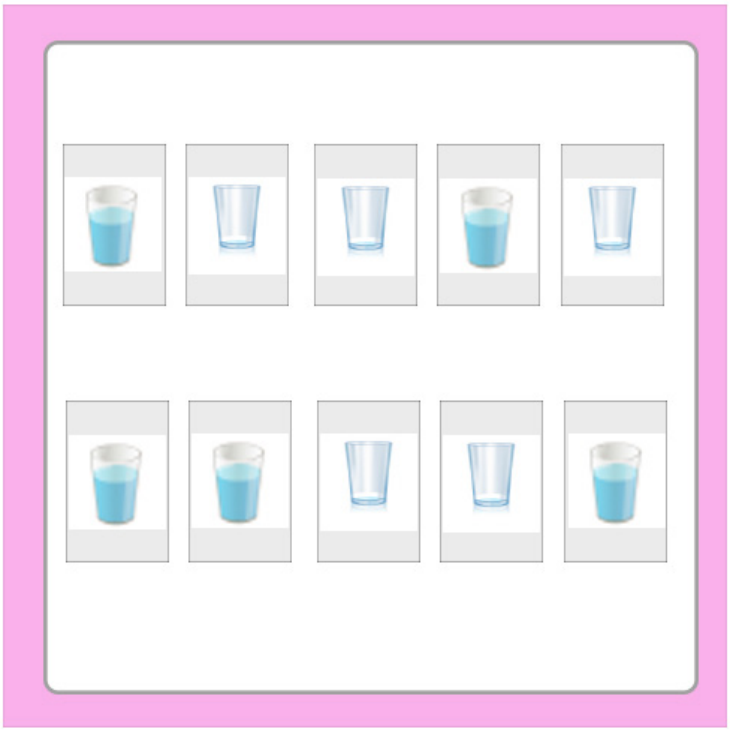

Rani has to count the number of empty glasses. Help her by filling the correct number in the box given below.

Rani has to fill ____ empty glasses.

Copyright © 2017 Macmillan Publishers India Private Limited. All rights reserved.

Q15.

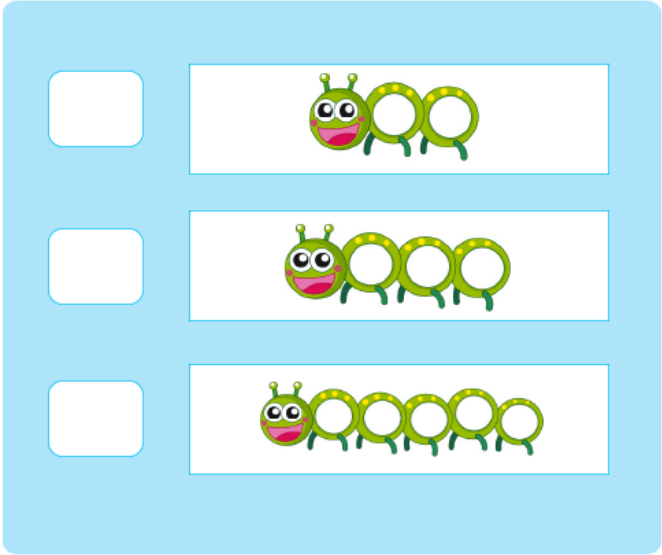

Tick (✓) the longest caterpillar.

Q16.

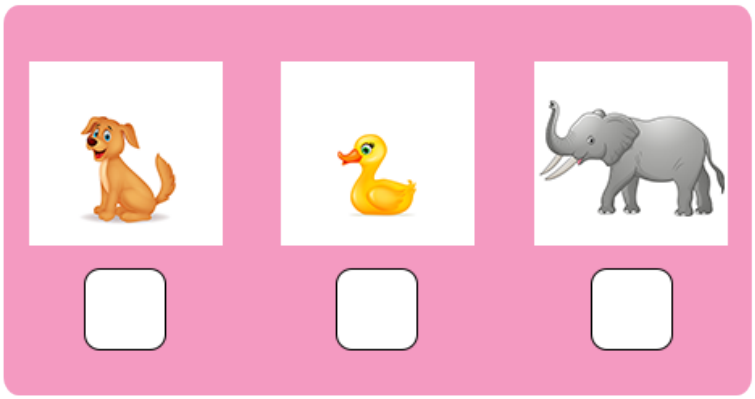

Tick (✓) the heaviest animal.

Q17.

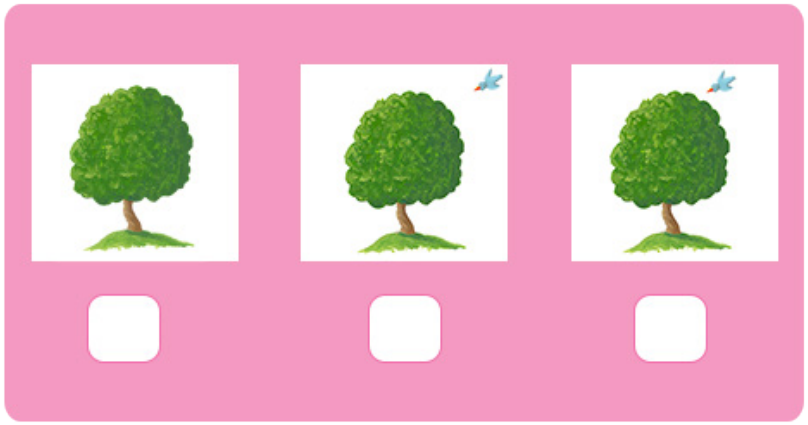

Tick (✓) the tree nearest to the bird.

Copyright © 2017 Macmillan Publishers India Private Limited. All rights reserved.

Answers

1.

a.

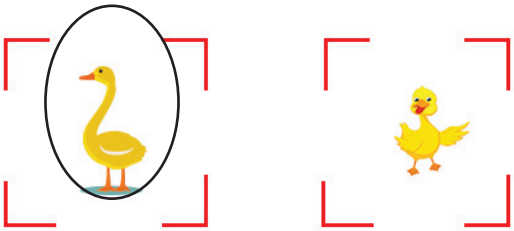

b.

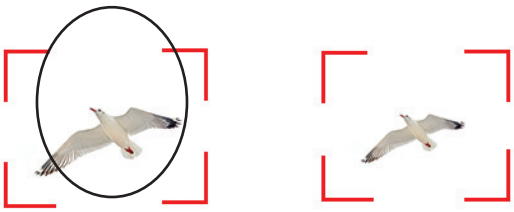

2.

a.

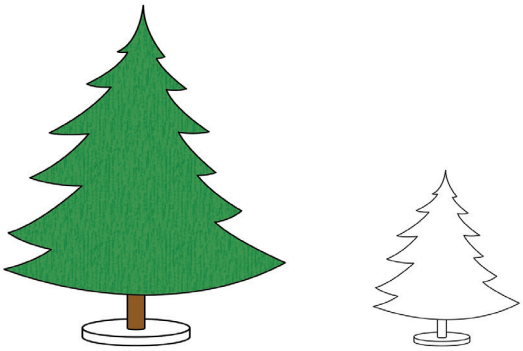

b.

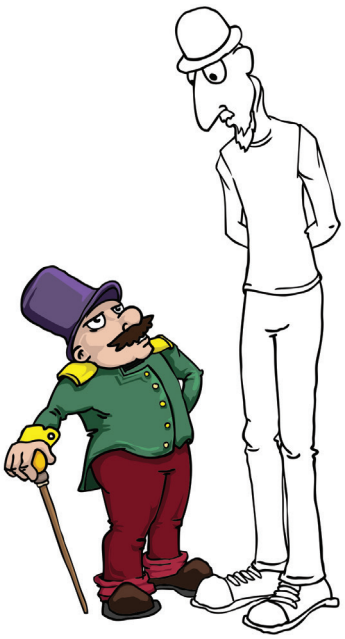

Copyright © 2017 Macmillan Publishers India Private Limited. All rights reserved.

3.

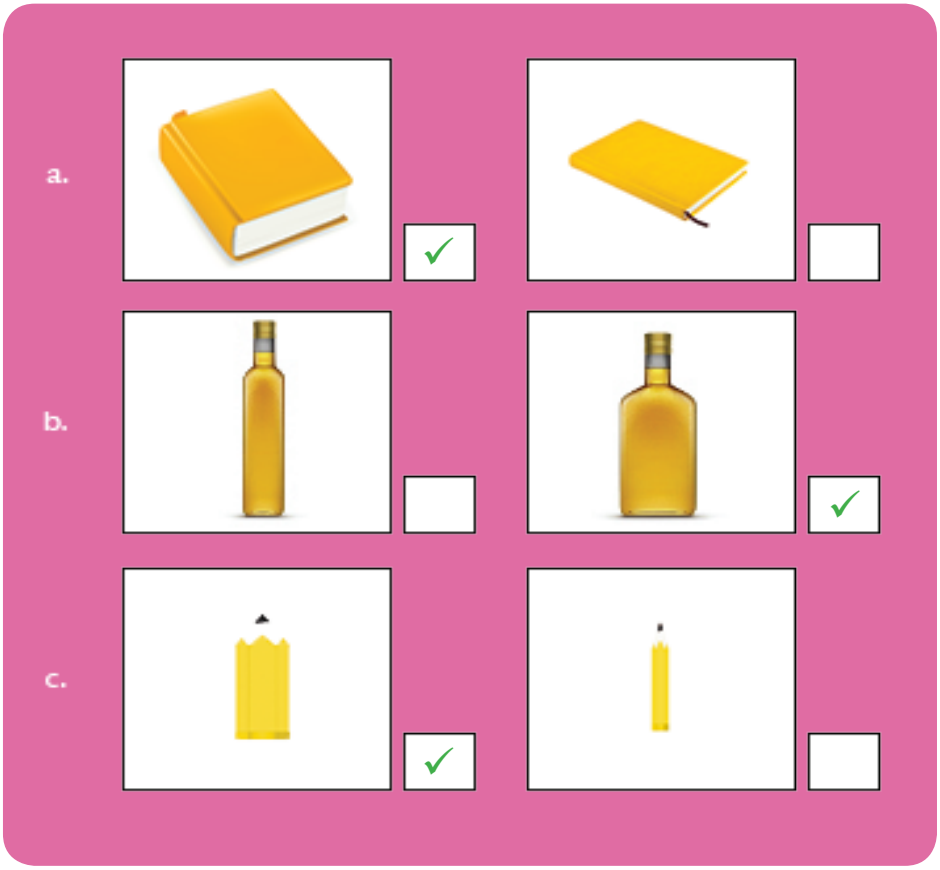

4.

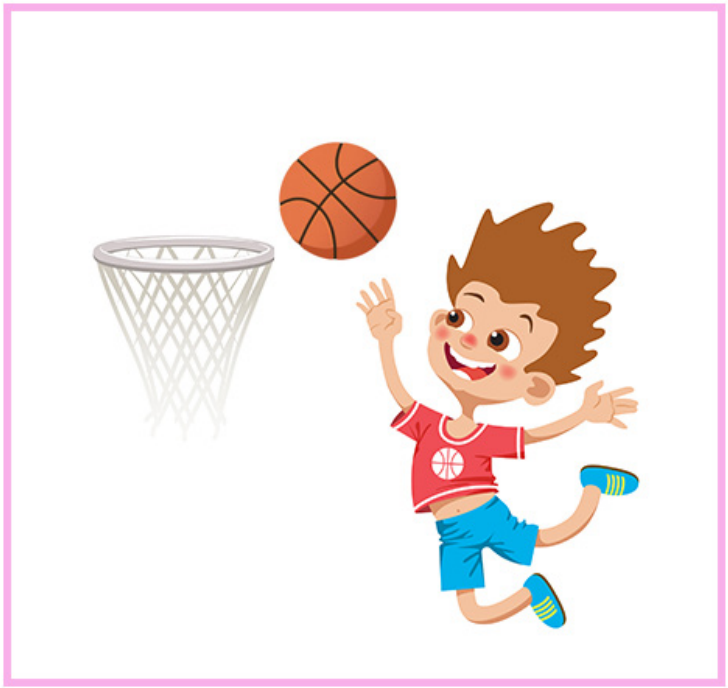

Copyright © 2017 Macmillan Publishers India Private Limited. All rights reserved.

5.

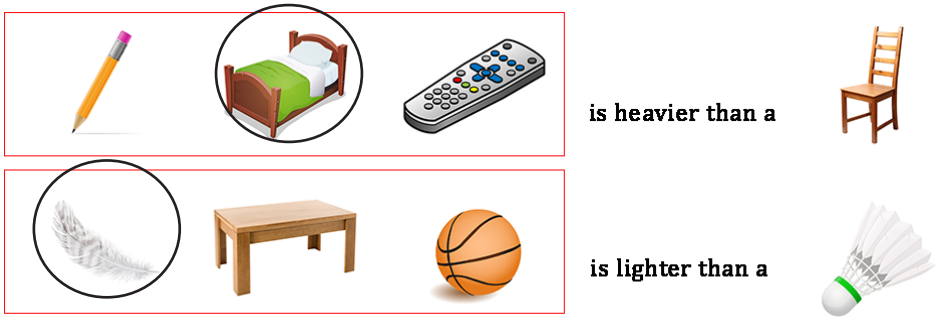

6.

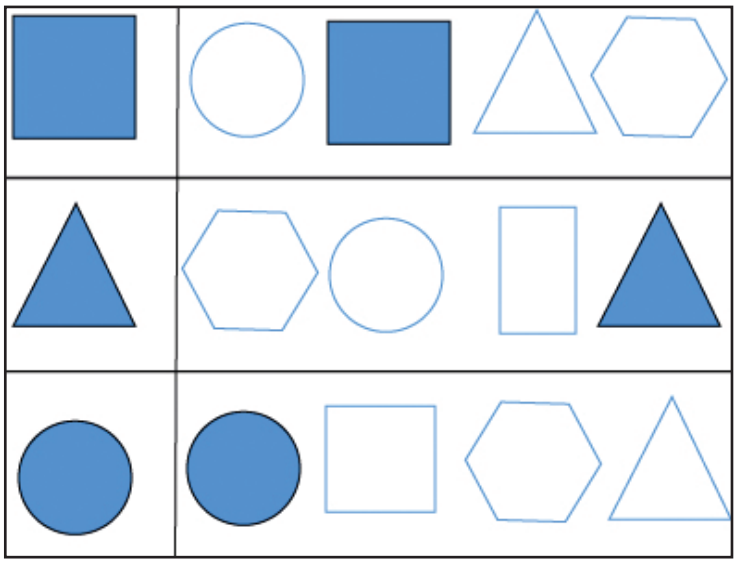

7.

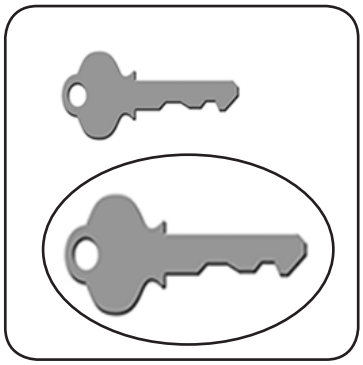

Copyright © 2017 Macmillan Publishers India Private Limited. All rights reserved.

8.

a. 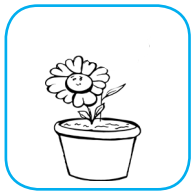 has less flowers than 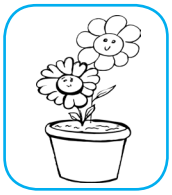 .

b. 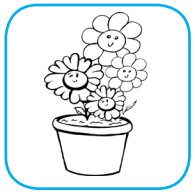 has more flowers than 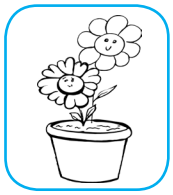 .

9.

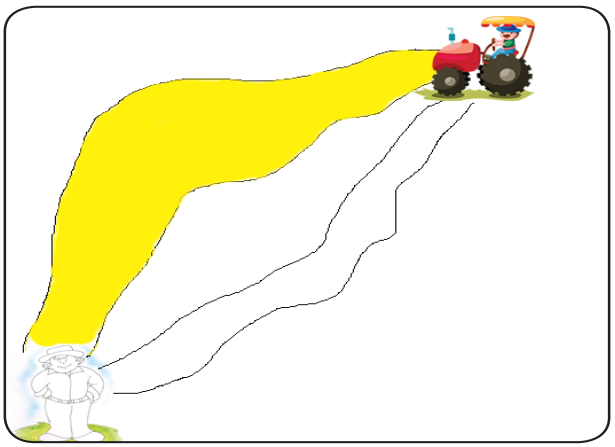

10.

a.

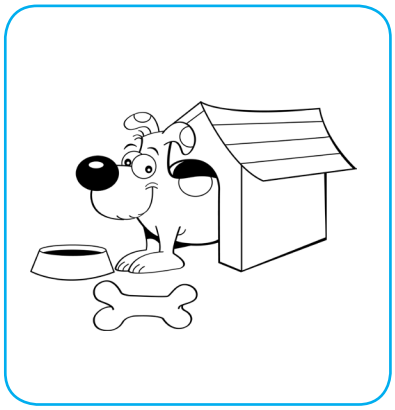

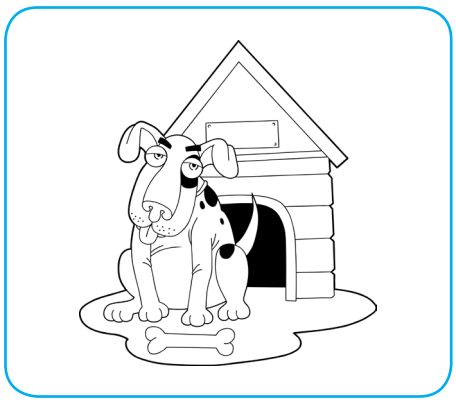

☐ ✓

Copyright © 2017 Macmillan Publishers India Private Limited. All rights reserved.

b.

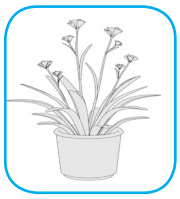

✓

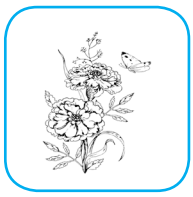

11.

T

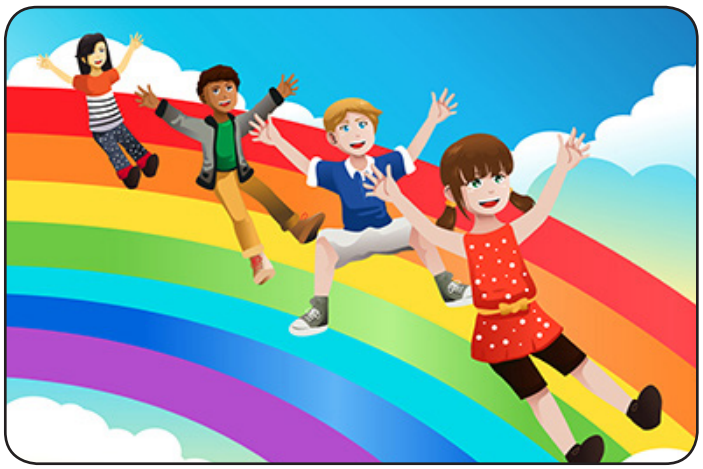

B

12.

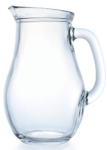

✓

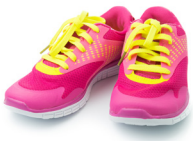

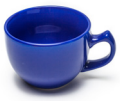

✓

13.

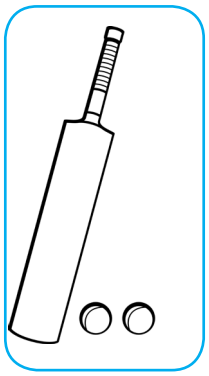

Copyright © 2017 Macmillan Publishers India Private Limited. All rights reserved.

14. Rani has to fill 5 empty glasses.

15.

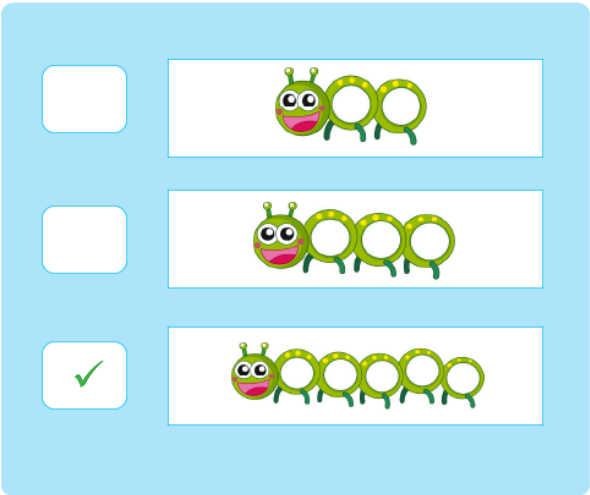

16.

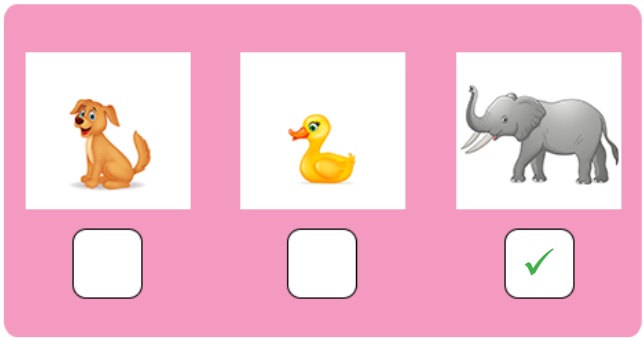

17.

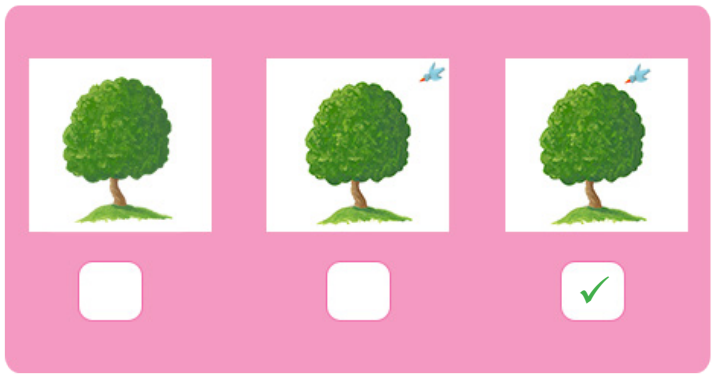

Copyright © 2017 Macmillan Publishers India Private Limited. All rights reserved.